Year 2 | Test 1

Name ..... Date .....

Time at start of test ..... Time at end of test .....

1) 22 ÷ 2 = ☐

2) 10 × 2 = ☐

3) 90 ÷ 10 = ☐

4) 2 × 5 = ☐

5) 5 × 3 = ☐

6) 12 ÷ 2 = ☐

7) 10 × 8 = ☐

8) 60 ÷ 5 = ☐

9) 50 ÷ 5 = ☐

10) 24 ÷ 2 = ☐

11) 10 × 2 = ☐

12) 10 × 6 = ☐

13) 2 × 5 = ☐

14) 120 ÷ 10 = ☐

15) 24 ÷ 2 = ☐

© Copyright 2018 Third Space Learning. You may photocopy this page.

Year 2 | Test 1 – Assessment

How did you do? Colour in the question numbers you got right below. Each number will be in more than one place!

Multiple of 2

1	2	4	6	10	11	13	15							

Multiple of 5

4	5	8	9	13										

Multiple of 10

2	3	7	11	12	14									

Multiplication

2	4	5	7	11	12	13								

Division

1	3	6	8	9	10	14	15							

© Copyright 2018 Third Space Learning. You may photocopy this page.

Year 2 | Test 2

Name ..... Date .....

Time at start of test ..... Time at end of test .....

1) 2 × 10 = ☐

2) 70 ÷ 10 = ☐

3) 10 × 4 = ☐

4) 2 × 8 = ☐

5) 16 ÷ 2 = ☐

6) 5 × 7 = ☐

7) 5 × 4 = ☐

8) 45 ÷ 5 = ☐

9) 5 × 5 = ☐

10) 16 ÷ 8 = ☐

11) 18 ÷ 2 = ☐

12) 5 ÷ 5 = ☐

13) 9 × 5 = ☐

14) 6 ÷ 2 = ☐

15) 10 × 11 = ☐

© Copyright 2018 Third Space Learning. You may photocopy this page.

Year 2 | Test 2 – Assessment

How did you do? Colour in the question numbers you got right below. Each number will be in more than one place!

Multiple of 2

1	4	5	11	14										

Multiple of 5

6	7	8	9	12	13									

Multiple of 10

1	2	3	15											

Multiplication

1	3	4	6	7	9	13	15							

Division

2	5	8	10	11	12	14								

© Copyright 2018 Third Space Learning. You may photocopy this page.

Year 2 | Test 3

Name ..... Date .....

Time at start of test ..... Time at end of test .....

1) 20 ÷ 2 = ☐

2) 6 ÷ 2 = ☐

3) 10 × 2 = ☐

4) 2 × 9 = ☐

5) 2 × 10 = ☐

6) 2 × 4 = ☐

7) 5 × 4 = ☐

8) 20 ÷ 5 = ☐

9) 16 ÷ 2 = ☐

10) 2 × 6 = ☐

11) 5 × 5 = ☐

12) 14 ÷ 2 = ☐

13) 10 × 7 = ☐

14) 24 ÷ 2 = ☐

15) 60 ÷ 10 = ☐

© Copyright 2018 Third Space Learning. You may photocopy this page.

Year 2 | Test 3 – Assessment

How did you do? Colour in the question numbers you got right below. Each number will be in more than one place!

Multiple of 2

1	2	3	4	5	6	9	10	12	14					

Multiple of 5

7	8	11												

Multiple of 10

3	5	13	15											

Multiplication

3	4	5	6	7	10	11	13							

Division

1	2	8	9	12	14	15								

© Copyright 2018 Third Space Learning. You may photocopy this page.

Year 2 | Test 4

Name ..... Date .....

Time at start of test ..... Time at end of test .....

1) 7 × 2 = ☐

2) 30 ÷ 2 = ☐

3) 10 × 5 = ☐

4) 5 × 9 = ☐

5) 8 × 10 = ☐

6) 20 ÷ 5 = ☐

7) 12 ÷ 2 = ☐

8) 60 ÷ 10 = ☐

9) 13 × 2 = ☐

10) 11 × 2 = ☐

11) 8 × 5 = ☐

12) 110 ÷ 10 = ☐

13) 5 × 7 = ☐

14) 3 × 2 = ☐

15) 80 ÷ 10 = ☐

© Copyright 2018 Third Space Learning. You may photocopy this page.

Year 2 | Test 4 – Assessment

How did you do? Colour in the question numbers you got right below. Each number will be in more than one place!

Multiple of 2

1	2	7	9	10	14									

Multiple of 5

3	4	6	11	13										

Multiple of 10

3	5	8	12	15										

Multiplication

1	3	4	5	9	10	11	13	14						

Division

2	6	7	8	12	15									

© Copyright 2018 Third Space Learning. You may photocopy this page.

Year 2 | Test 5

Name ..... Date .....

Time at start of test ..... Time at end of test .....

1) $2 \times 6 =$ ☐

2) $6 \div 2 =$ ☐

3) $5 \times 12 =$ ☐

4) $5 \times 10 =$ ☐

5) $5 \times 9 =$ ☐

6) $2 \times 5 =$ ☐

7) $10 \times 3 =$ ☐

8) $22 \div 2 =$ ☐

9) $14 \div 2 =$ ☐

10) $60 \div 10 =$ ☐

11) $3 \times 2 =$ ☐

12) $10 \div 2 =$ ☐

13) $2 \times 11 =$ ☐

14) $4 \div 2 =$ ☐

15) $2 \times 12 =$ ☐

© Copyright 2018 Third Space Learning. You may photocopy this page.

Year 2 | Test 5 – Assessment

How did you do? Colour in the question numbers you got right below. Each number will be in more than one place!

Multiple of 2

1	2	6	8	9	11	12	13	14	15					

Multiple of 5

3	4	5	6											

Multiple of 10

4	7	10	12											

Multiplication

1	3	4	5	6	7	11	13	15						

Division

2	8	9	10	12	14									

© Copyright 2018 Third Space Learning. You may photocopy this page.

Year 2 | Test 1 – Answers

1) 22 ÷ 2 = **11**

2) 10 × 2 = **20**

3) 90 ÷ 10 = **9**

4) 2 × 5 = **10**

5) 5 × 3 = **15**

6) 12 ÷ 2 = **6**

7) 10 × 8 = **80**

8) 60 ÷ 5 = **12**

9) 50 ÷ 5 = **10**

10) 24 ÷ 2 = **12**

11) 10 × 2 = **20**

12) 10 × 6 = **60**

13) 2 × 5 = **10**

14) 120 ÷ 10 = **12**

15) 24 ÷ 2 = **12**

© Copyright 2018 Third Space Learning. You may photocopy this page.

Year 2 | Test 2 – Answers

1) $2 \times 10 =$ **20**

2) $70 \div 10 =$ **7**

3) $10 \times 4 =$ **40**

4) $2 \times 8 =$ **16**

5) $16 \div 2 =$ **8**

6) $5 \times 7 =$ **35**

7) $5 \times 4 =$ **20**

8) $45 \div 5 =$ **9**

9) $5 \times 5 =$ **25**

10) $16 \div 8 =$ **2**

11) $18 \div 2 =$ **9**

12) $5 \div 5 =$ **1**

13) $9 \times 5 =$ **45**

14) $6 \div 2 =$ **3**

15) $10 \times 11 =$ **110**

© Copyright 2018 Third Space Learning. You may photocopy this page.

Year 2 | Test 3 – Answers

1) 20 ÷ 2 = **10**

2) 6 ÷ 2 = **3**

3) 10 × 2 = **20**

4) 2 × 9 = **18**

5) 2 × 10 = **20**

6) 2 × 4 = **8**

7) 5 × 4 = **20**

8) 20 ÷ 5 = **4**

9) 16 ÷ 2 = **8**

10) 2 × 6 = **12**

11) 5 × 5 = **25**

12) 14 ÷ 2 = **7**

13) 10 × 7 = **70**

14) 24 ÷ 2 = **12**

15) 60 ÷ 10 = **6**

© Copyright 2018 Third Space Learning. You may photocopy this page.

Year 2 | Test 4 – Answers

1) 7 × 2 = **14**

2) 30 ÷ 2 = **15**

3) 10 × 5 = **50**

4) 5 × 9 = **45**

5) 8 × 10 = **80**

6) 20 ÷ 5 = **4**

7) 12 ÷ 2 = **6**

8) 60 ÷ 10 = **6**

9) 13 × 2 = **26**

10) 11 × 2 = **22**

11) 8 × 5 = **40**

12) 110 ÷ 10 = **11**

13) 5 × 7 = **35**

14) 3 × 2 = **6**

15) 80 ÷ 10 = **8**

© Copyright 2018 Third Space Learning. You may photocopy this page.

Year 2 | Test 5 – Answers

1) $2 \times 6 =$ **12**

2) $6 \div 2 =$ **3**

3) $5 \times 12 =$ **60**

4) $5 \times 10 =$ **50**

5) $5 \times 9 =$ **45**

6) $2 \times 5 =$ **10**

7) $10 \times 3 =$ **30**

8) $22 \div 2 =$ **11**

9) $14 \div 2 =$ **7**

10) $60 \div 10 =$ **6**

11) $3 \times 2 =$ **6**

12) $10 \div 2 =$ **5**

13) $2 \times 11 =$ **22**

14) $4 \div 2 =$ **2**

15) $2 \times 12 =$ **24**

© Copyright 2018 Third Space Learning. You may photocopy this page.

Do you have a group of pupils who need a boost in maths this term?

Each pupil could receive a personalised lesson every week from our specialist 1-to-1 maths tutors.

- Raise attainment
- Plug any gaps or misconceptions
- Boost confidence

Speak to us:

thirdspacelearning.com

0203 771 0095

hello@thirdspacelearning.com

THIRD SPACE LEARNING